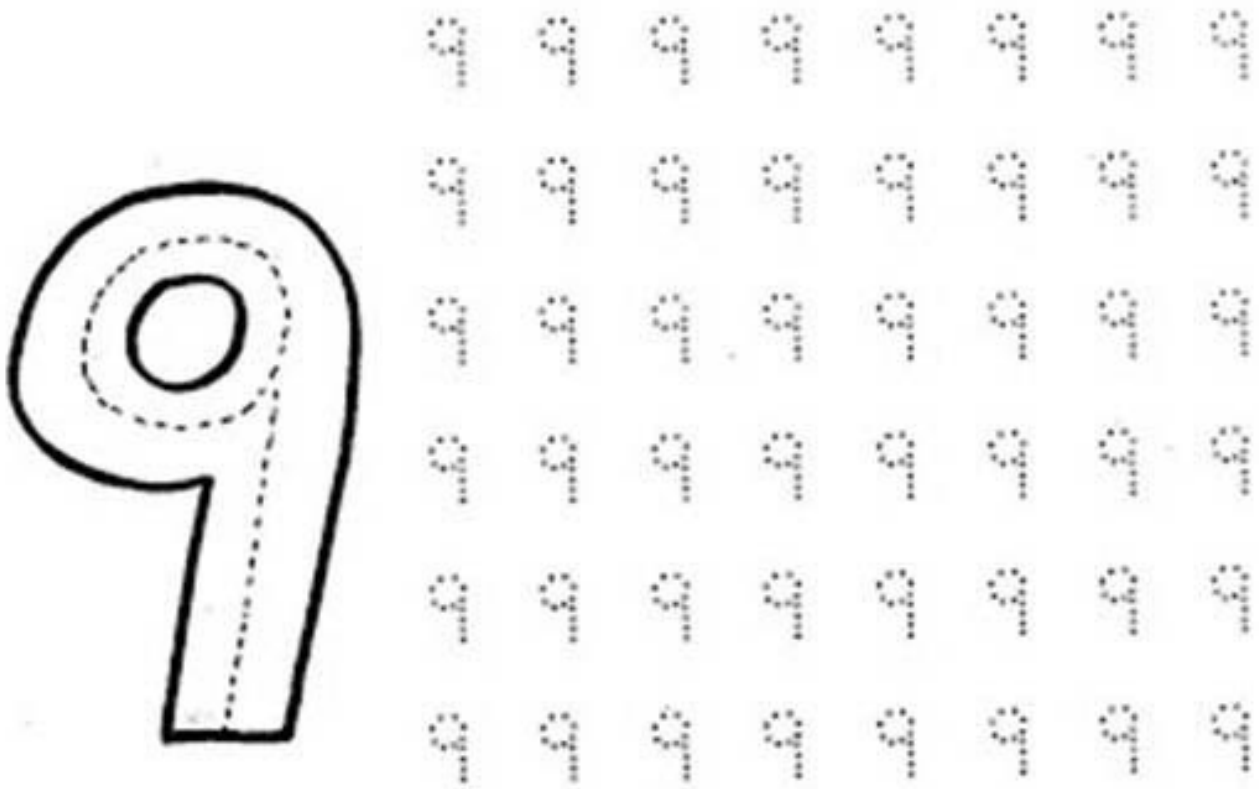

NOVE ALUNNI SONO NATI IL **NONO** **MESE** DELL' ANNO CHE E' .....

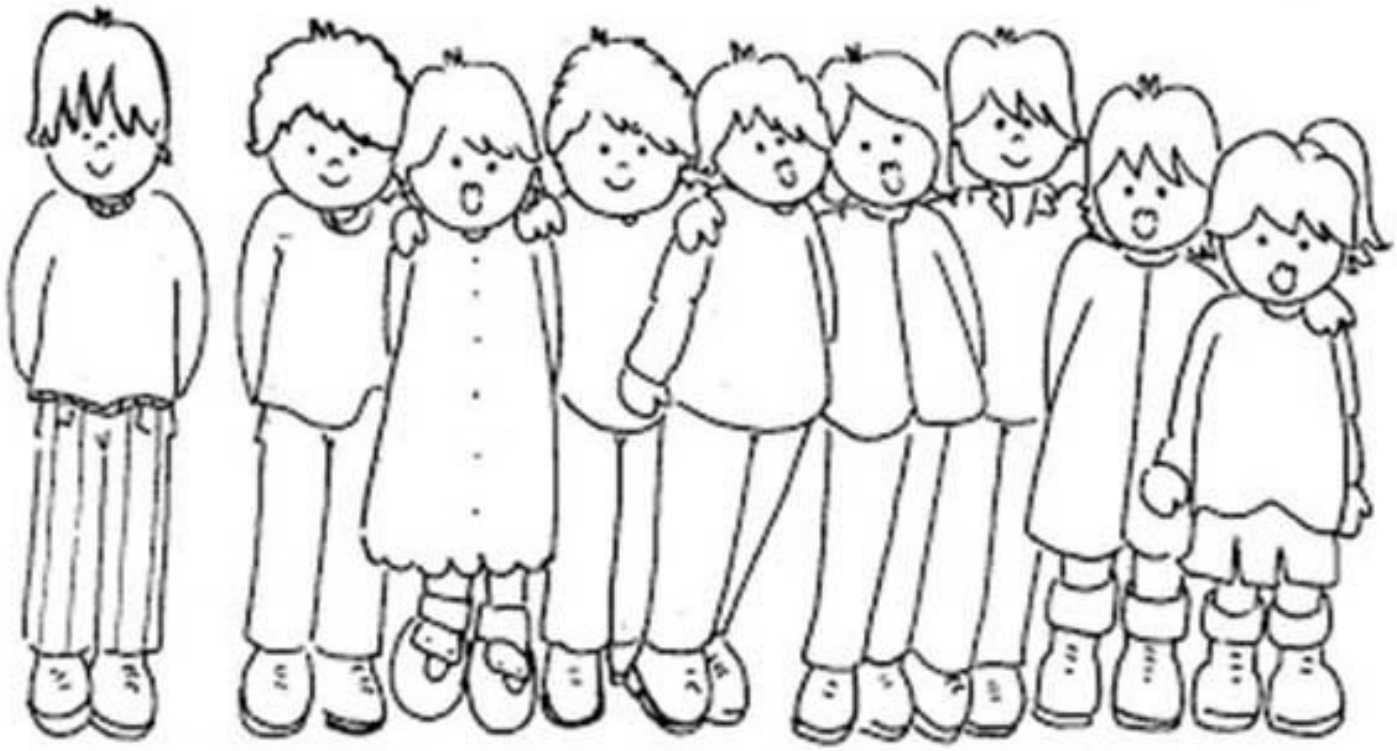

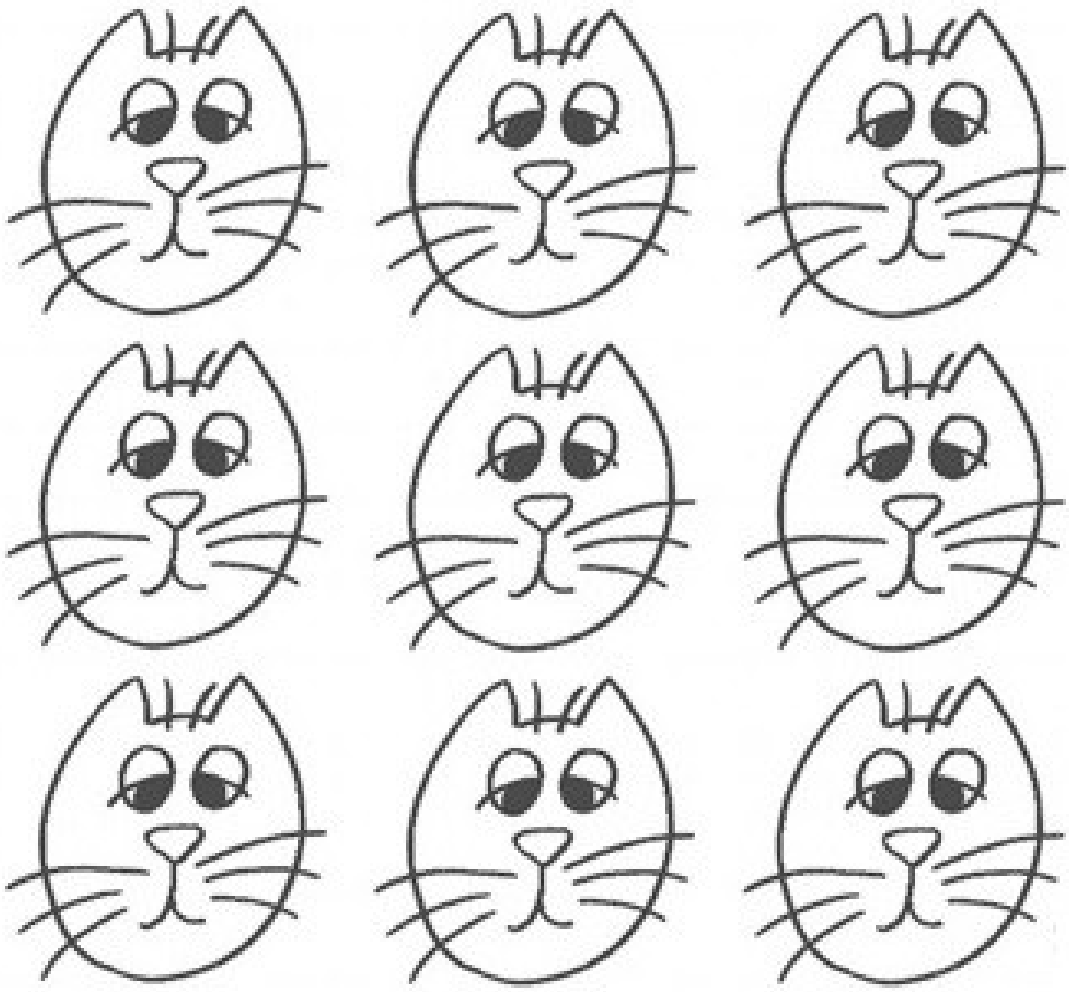

QUANTI GATTI? 8 6 9

SCRIVI IN PAROLA.....

DISEGNA TANTI PESCIOLINI

QUANTI SONO I GATTINI

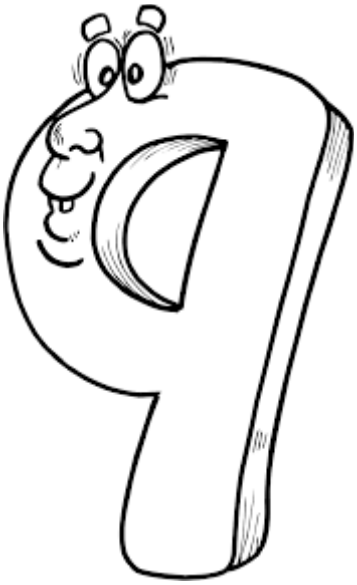

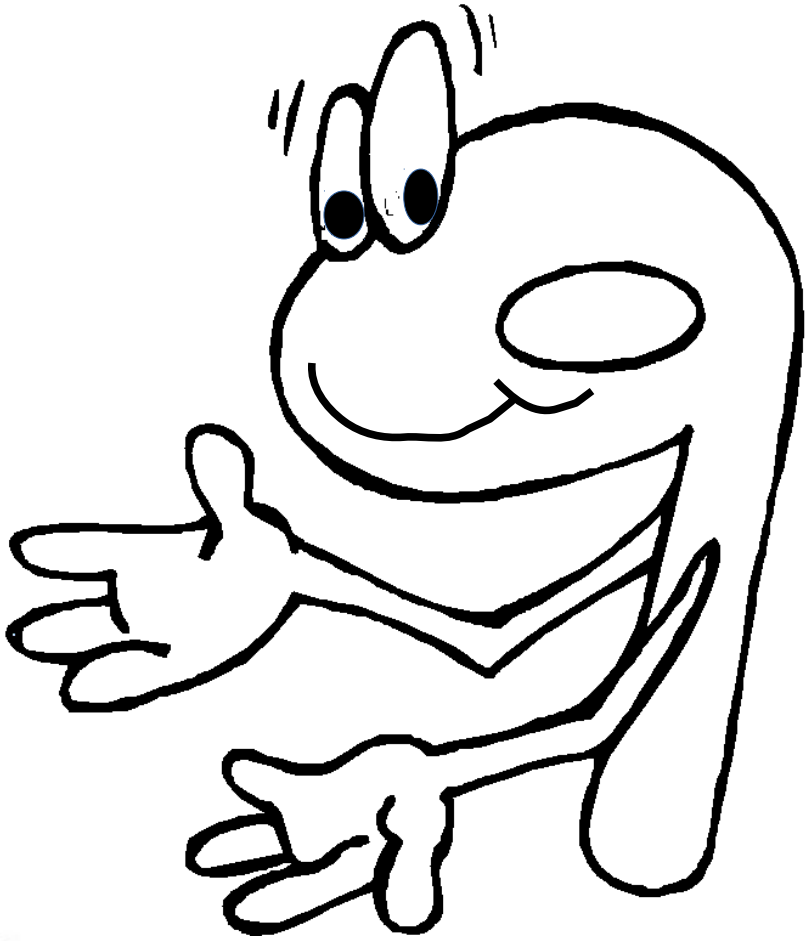

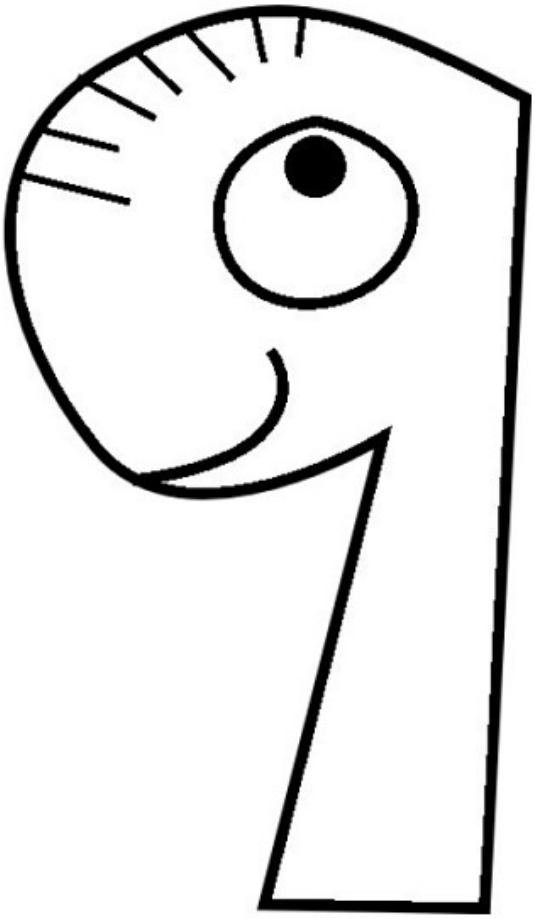

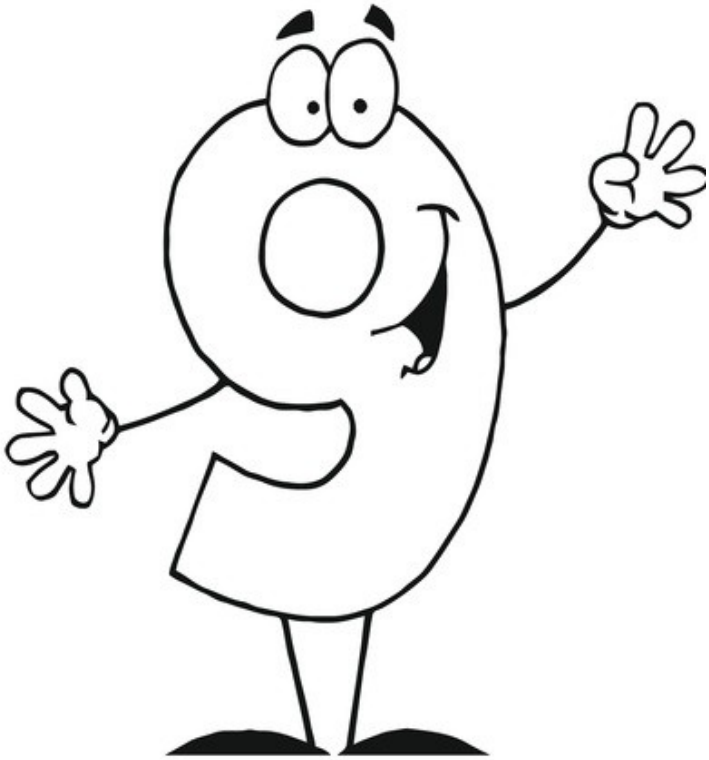

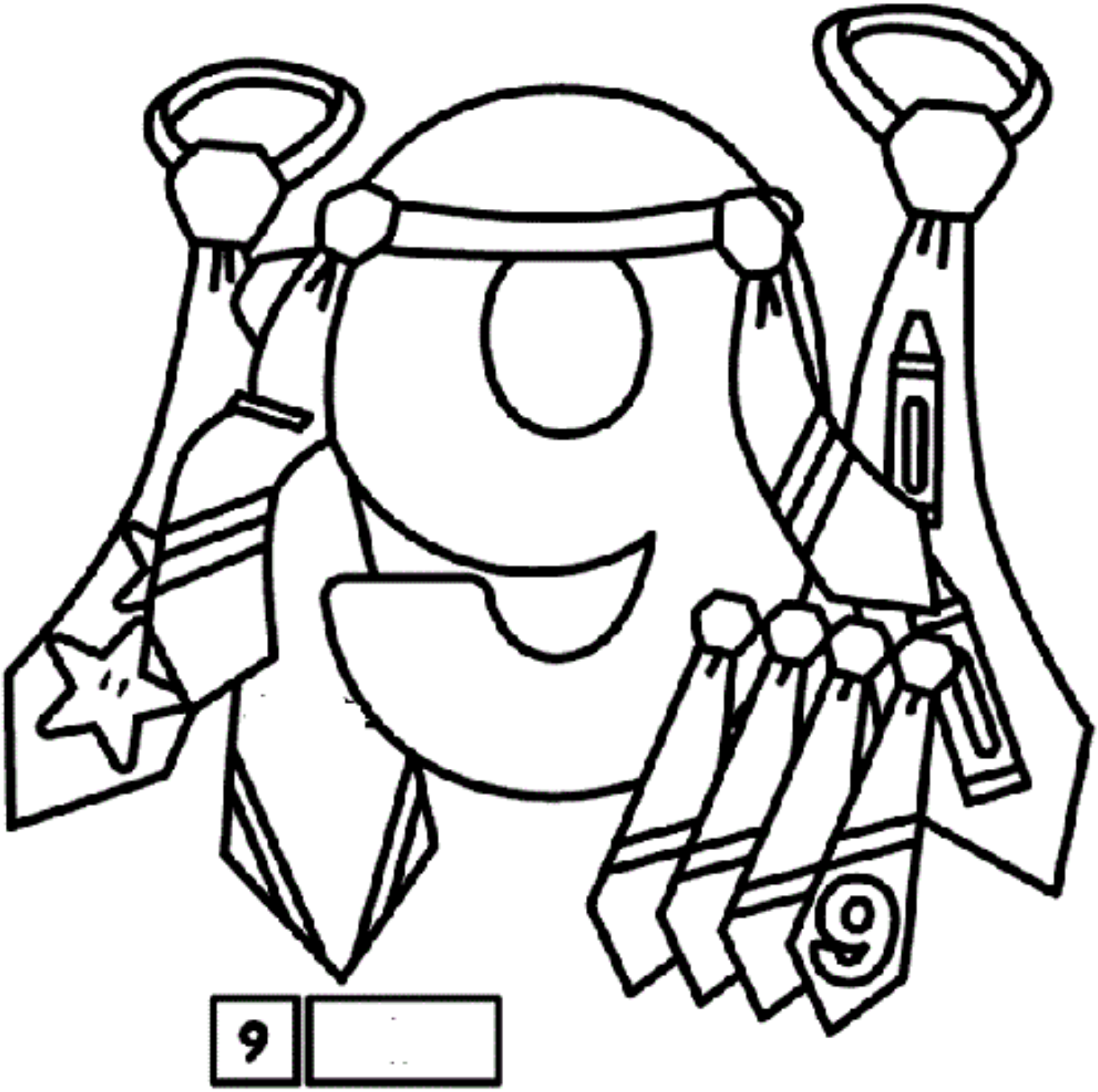
9

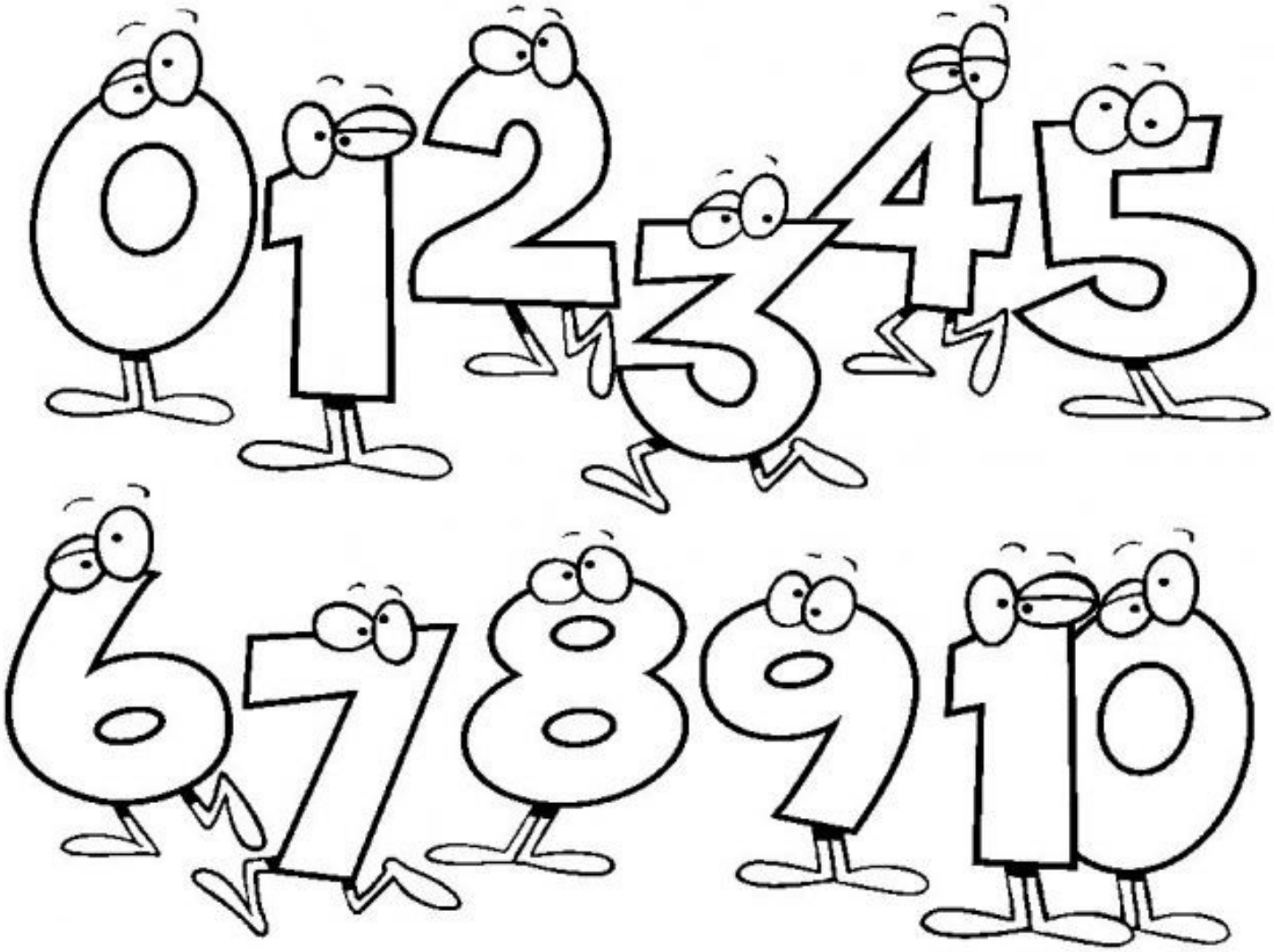

COLLEGA I NUMERI ORDINALI AI CARDINALI

TERZO

SESTO

OTTAVO

SECONDO

QUARTO

PRIMO

QUINTO

DECIMO

NONO

SETTIMO

BY TATEEFATE.COM

MAESTRA GABRIELLA

I numeri amici del 9

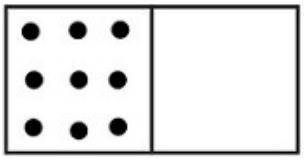

☐ + ☐ = ☐

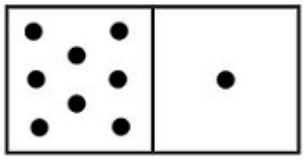

☐ + ☐ = ☐

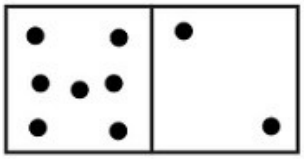

☐ + ☐ = ☐

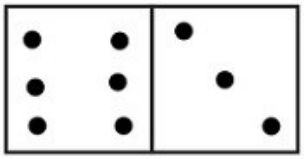

☐ + ☐ = ☐

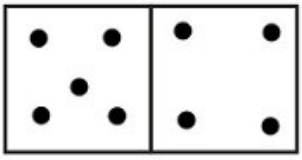

☐ + ☐ = ☐

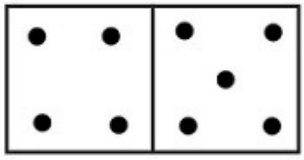

☐ + ☐ = ☐

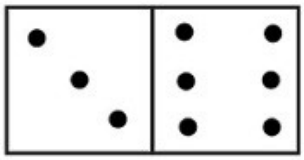

☐ + ☐ = ☐

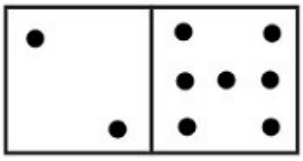

☐ + ☐ = ☐

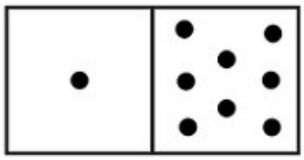

☐ + ☐ = ☐

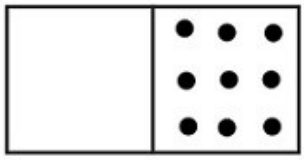

☐ + ☐ = ☐

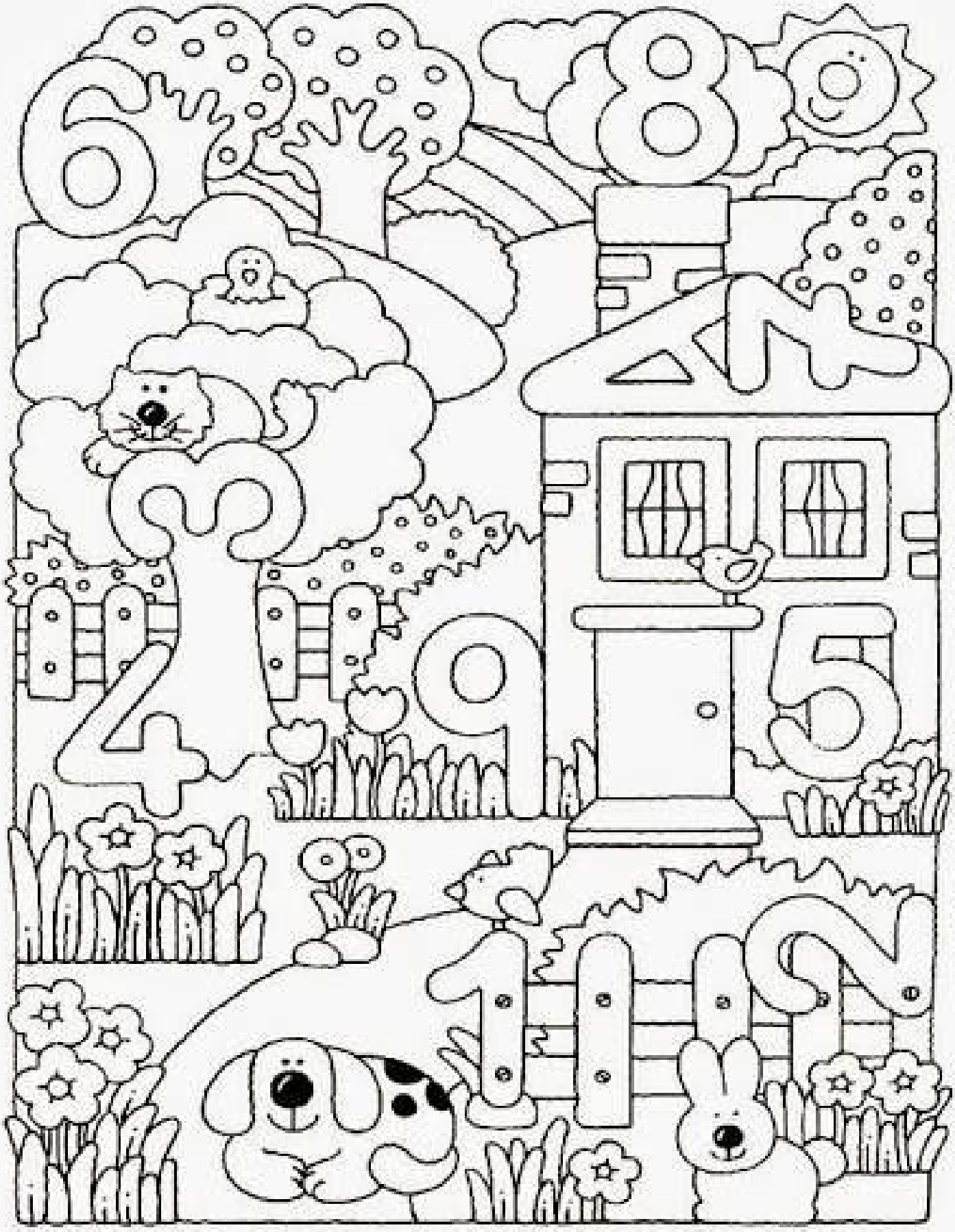

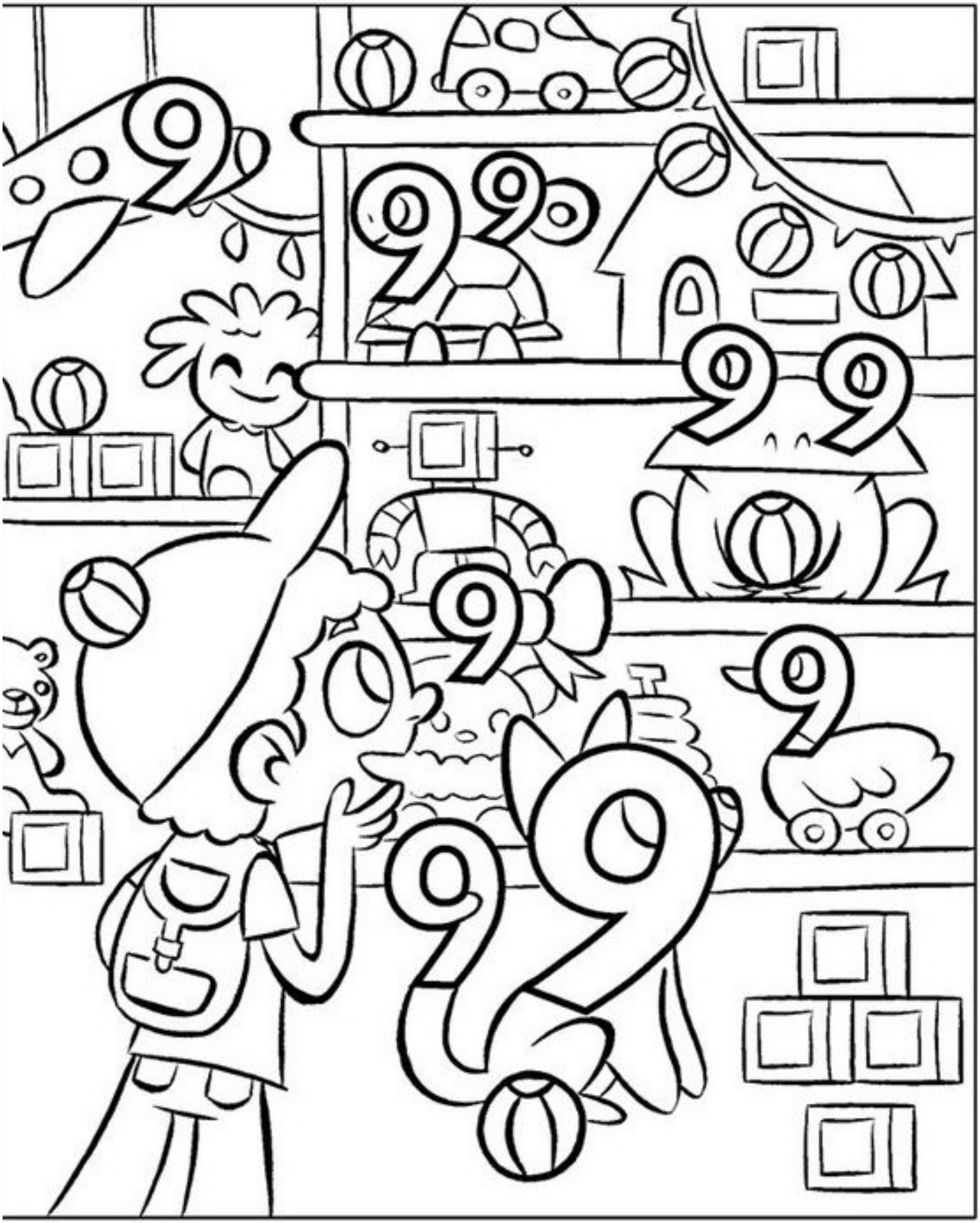

Traccia

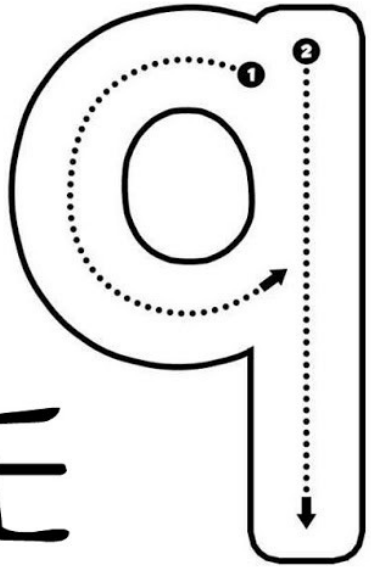

NOVE

Ripassa

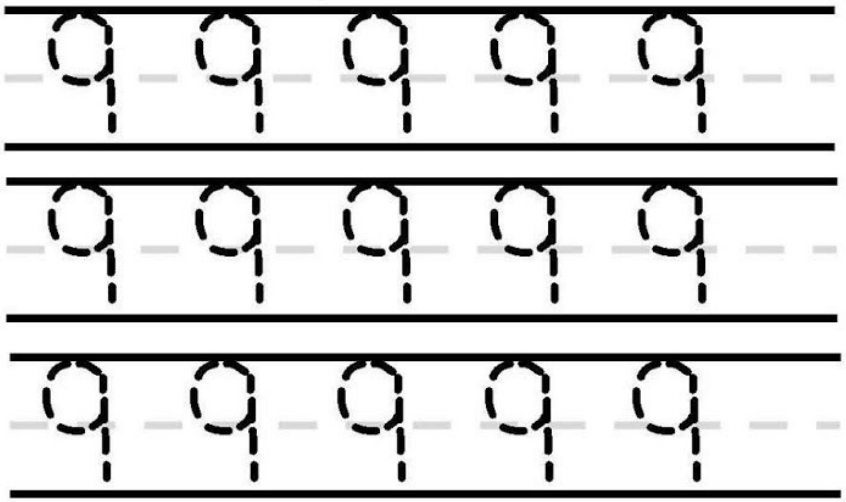

Conta e Colora

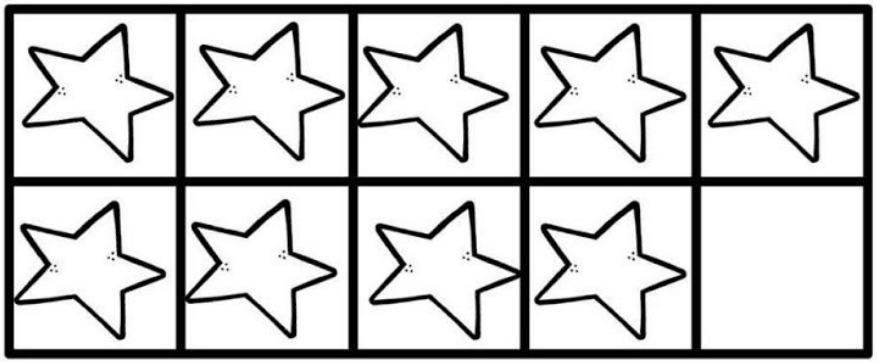

Conta e Colora

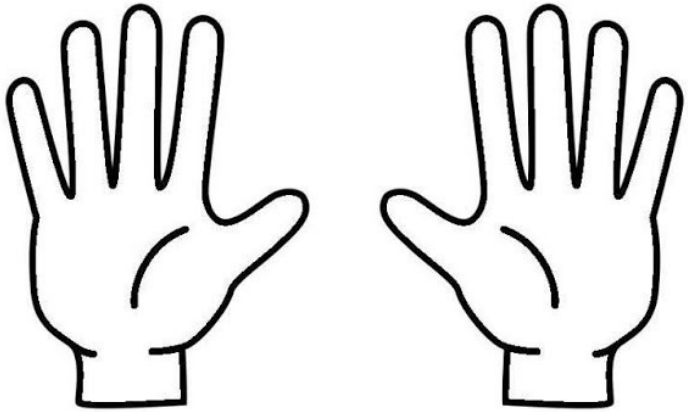

NUMBER 9 RAGGRUPPA 3 +3+3 =.....

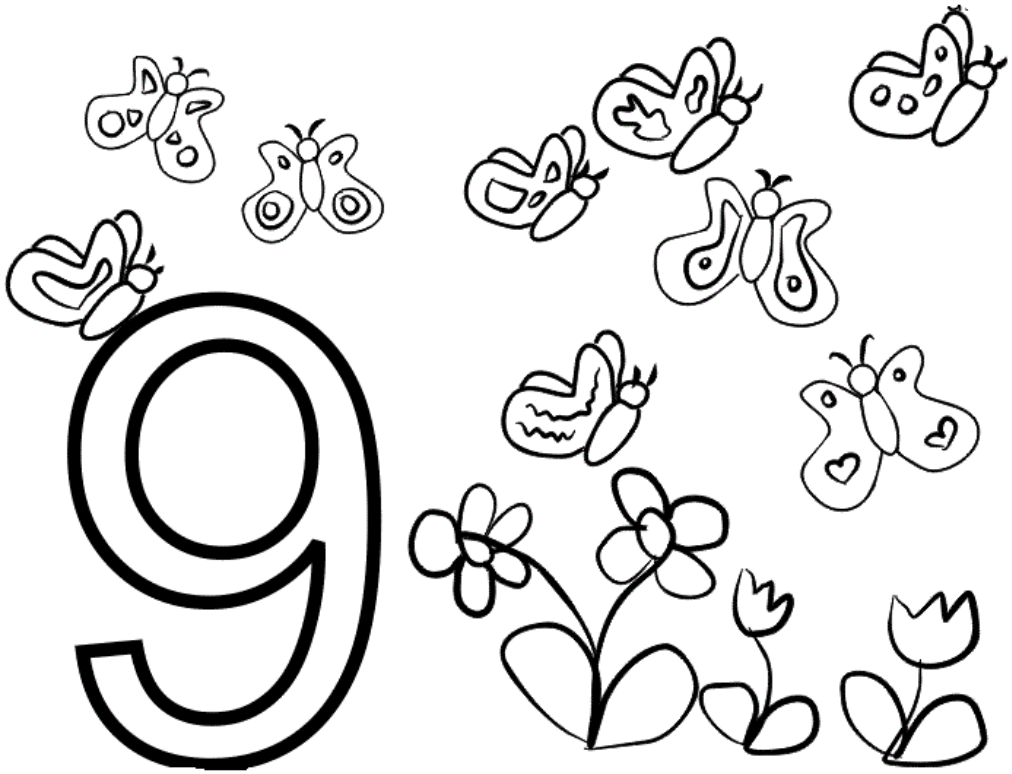

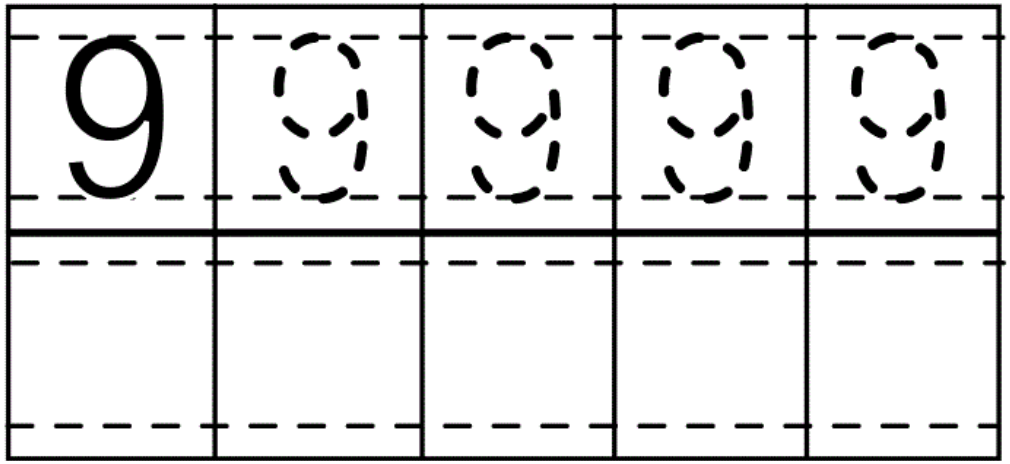

RAGGRUPPA 3 e POI 6=

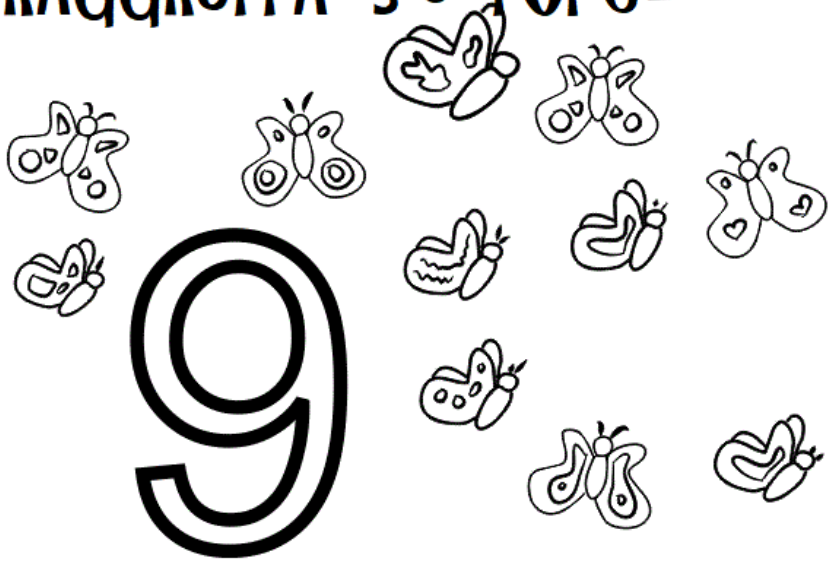

RAGGRUPPA 4 E POI 5=

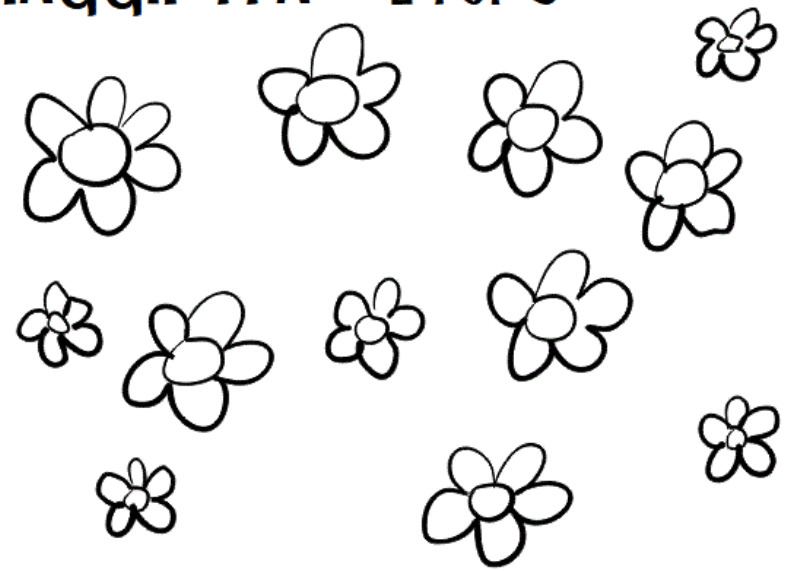

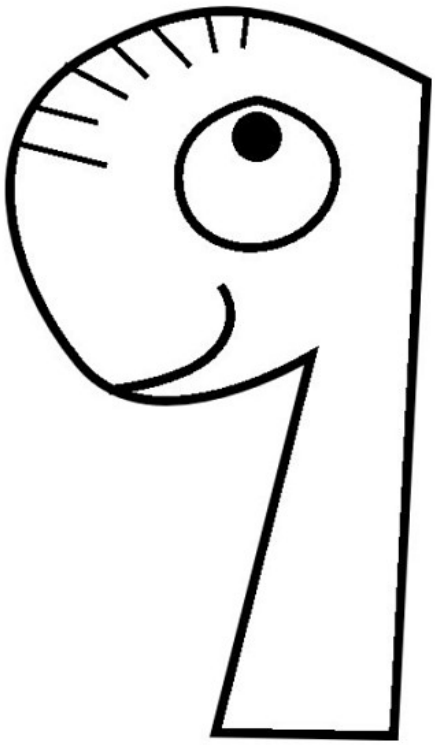

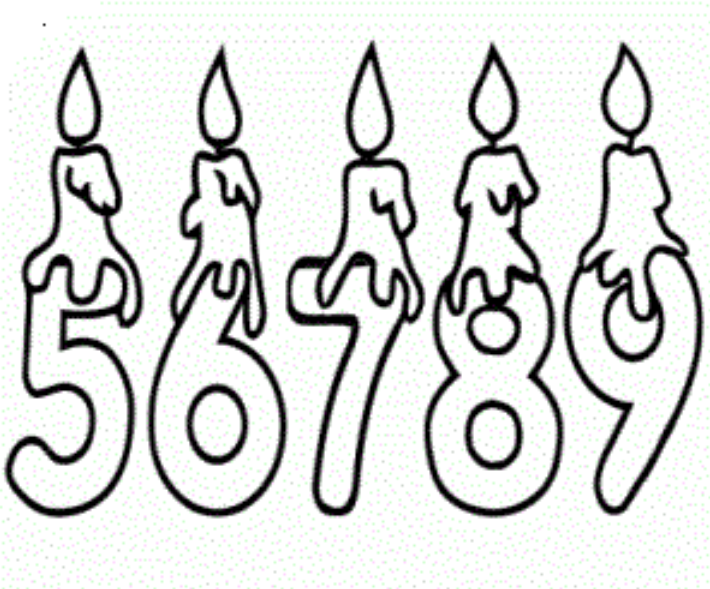

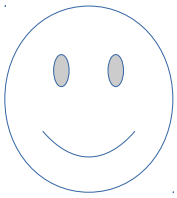

DISEGNA LE CANDELINE CON I NUMERI

CHE PRECEDONO QUELLI

PRESENTI NELLA SCHEDA

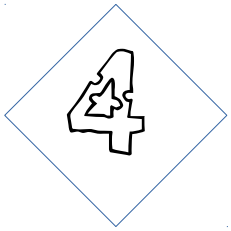

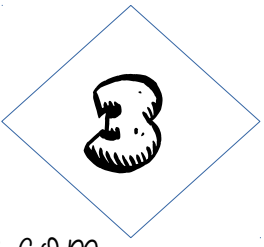

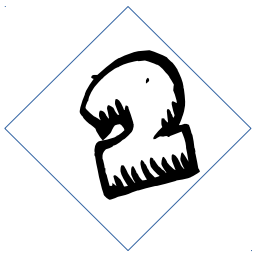

DISEGNA LA TUA TORTA DI COMPLEANNO CON LE CANDELINE

QUANTE SONO?

QUANTE CANDELINE MANCANO
PER ARRIVARE
AL NUMERO NOVE?

by tateefate.com